The Staff, Clefs and Naming Notes

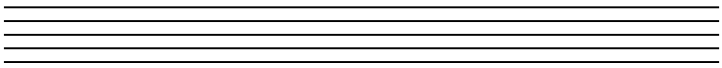

Music is most often written on or between five lines called a **staff**

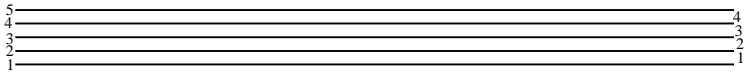

The lines are numbered from the bottom up, 1 to 5. The spaces are numbered from the bottom up, 1 to 4.

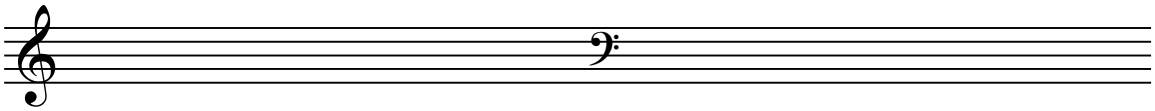

A sign called a clef is placed at the beginning of every line of music. Two commonly used clefs are the Treble clef and the Bass clef. Draw 5 treble clefs and 5 bass clefs on the staff below.

Treble clef

Bass Clef

The treble clef is also called the G clef because the centre of the sign encircles the second line, on which the note G is written

The bass clef is also called the F clef because the two dots are placed on both sides of the fourth line, on which the note F is written

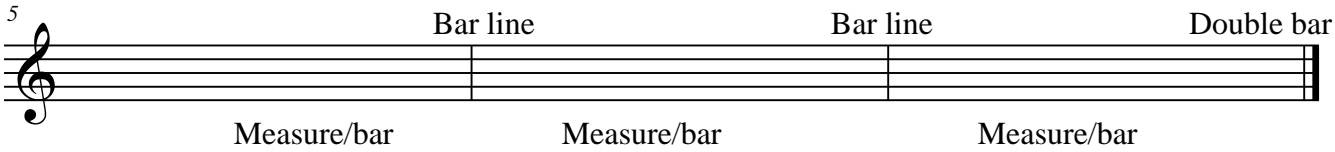

Most music is divided into small groups called measures or bars. Measures (bars) are separated using bar lines. A double bar marks the end of a piece of music.

Review:

1. Music is written on a _____ that has 5 _____ and 4 _____.

2. Two commonly used clefs are the _____ clef and the _____ clef.

3. Music is divided into small groups called _____ separated by _____ .

Note Names

The first seven letters of the alphabet are used to name the lines and spaces on the staff.

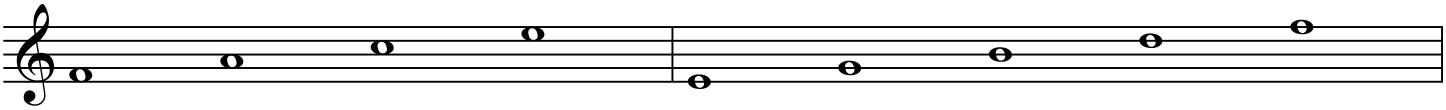

Note names on the treble clef

F A C E E G B D F

The spaces in the treble clef spell: FACE

To remember the lines in the treble clef use: **E**very **G**ood **B**oy **D**eserves **F**udge

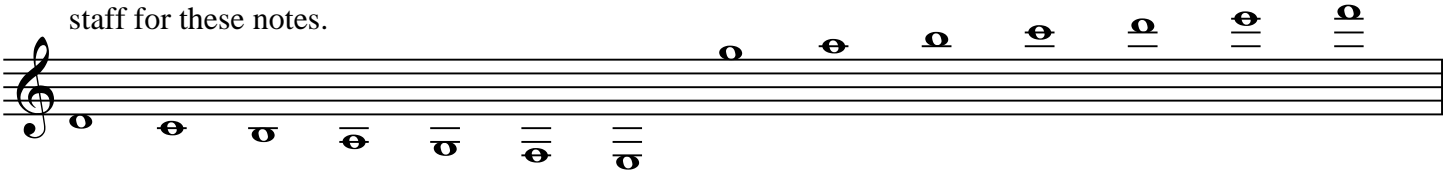

Some tones are too high or too low to be placed in the staff. Short lines called leger lines are added to the staff for these notes.

D C B A G F E G A B C D E F

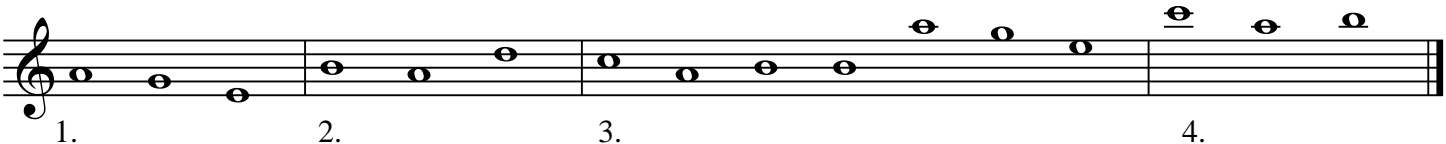

Write the names of the these notes on the line below. Each measure will spell a word.

1._____ 2._____ 3._____ 4._____

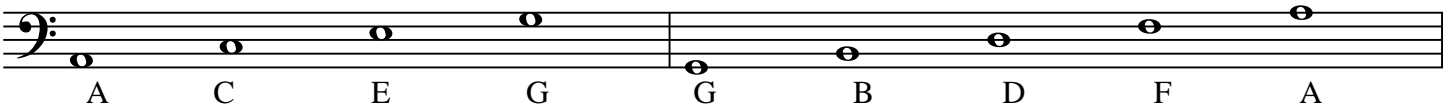

Note Names in the Bass Clef

A C E G G B D F A

To remember the spaces in bass clef: **A**ll **C**ows **E**at **G**rass

To remember the lines in bass clef use: **G**ood **B**oys **D**eserve **F**udge **A**lways

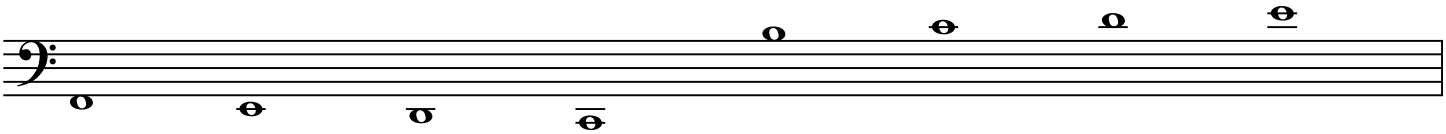

Leger lines are also used in the bass clef.

F E D C B C D E

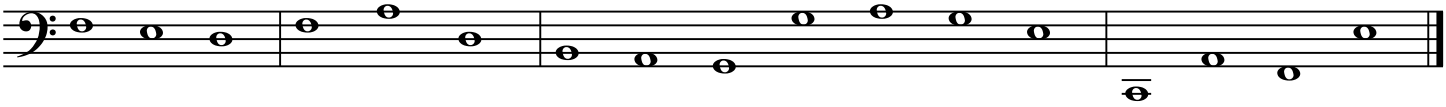

Write the names of the these notes on the line below. Each measure will spell a word.

1. _____ 2. _____ 3. _____ 4. _____

Review Exercises

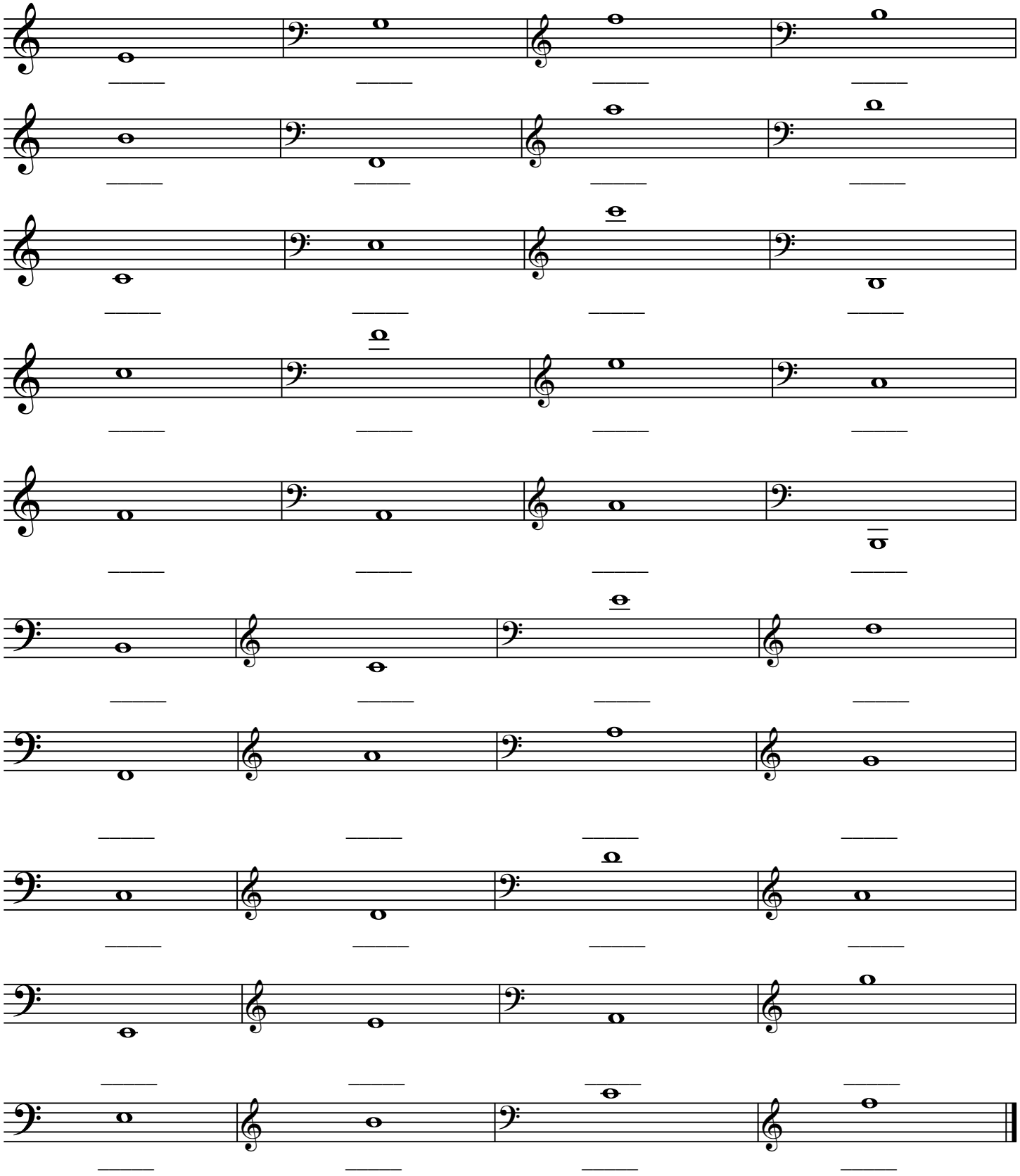

Write the name of each of the following notes.